EMMANUEL MISSION SR SEC SCHOOL, BEAWAR

ONLINE CLASSES

WEEK – 32 (19.10.2020)

CLASS – III

****

English: Kindly see below

Hindi: https://youtu.be/5LTaraSanhI

Mathematics: Kindly see below

General Science: Kindly see below

Social Studies: Kindly see below

Computer Science: Kindly see below

General Knowledge: https://youtu.be/8SdlOJ-Eitw

Moral Science: Kindly see below

Physical Education: https://youtu.be/I5hh8e01ZHo

Music (Guitar): https://youtu.be/JKO0wF7zXs4

Music (Keyboard): https://youtu.be/vzRRurIpuJ4

Health & Sanitation: https://youtu.be/b0j5SQx-puE

Art Education: https://youtu.be/Ky3ZL0kmAEc

****

EMMANUEL MISSION SR SEC SCHOOL, BEAWAR
ENGLISH - I
CLASS - III
Lesson-6 The Great Escape

Answer these questions.

1."**What shall we do? "said Dorothy sadly.**

What made Dorothy sad?

Ans. When Dorothy saw a very wide and deep ditch with big pointed rocks at the bottom and steep sides, that made Dorothy sad.

2." I am terribly afraid of falling myself. "Who is the speaker? From where is he afraid of falling?

Ans. The cowardly lion was the speaker. He was afraid of falling into the ditch.

3." If you cannot jump over the ditch and fall, it would not hurt me at all. "Why do you think the fall would not have hurt the Scarecrow at all?

Ans. The fall would have not hurt the Scarecrow at all because it was a non-living thing made of straw.

4." That must be the Kalidahs. "Who are Kalidahs? Where did they hear the noise made by Kalidahs?

Ans. Kalidahs were fighting beasts with bodies like bears and heads like tigers. They heard the noise from deep inside the forest.

5." That is a great idea, "said the Lion. Which idea is the Lion talking about?

Ans. The lion was talking about the idea given by the Scarecrow to chop the tree close to the ditch which would fall to the other side and they could cross the ditch by walking over it.

6.**Quick, cried the Scarecrow. How did the Scarecrow stop the Kalidahs from reaching them**?

Ans. The Scarecrow stopped the Kalidahs from reaching by asking Tin woodman to chop the end of the tree on their side of the ditch.

7."I wish I had a heart to beat. "Who is the speaker? Why does he say so?

Ans. The speaker was Tin woodman. He said so because she also wanted to have a heart which could beat as the lion's heart was beating.

A. Complete these sentences in your own words. (Page no-48)

1.The Scarecrow suggested they jump over the ditch because they had to reach to the other side.

2.All of them were very pleased to see how easily the Lion jumped over the ditch.

3.They came across another ditch, but this one was very broad and deep.

4.Dorothy screamed and the Scarecrow fell over backward because the lion gave out a loud and terrible roar.

5.The Cowardly Lion drew a long breath of relief because the beasts fell into the ditch.

A. Complete these sentences with the adjective phrases from the box. (Page-50)

1.I am a little sad as I did not visit Grandma this summer.

2.I am much taller than everybody else in my class.

3.The cat looks sleepy but she's actually quite awake.

4.He is very strong. I think he can lift a car!

5.The tortoise was slow but steady, so it won the race.

6.I have washed the shirt many times. But you can still see a light brown stain.

7.If it's not too hot and sunny, we'll go for a walk.

8.A fully grown tiger weighs more than 300 kilograms.

B. Read these describing words in the box. Write them before or after the main words below to form suitable noun phrases. (Pg.51)

1. A lioness with its cub.

2. Vegetables in the cooker.

3. Long and thin legs.

4. Kind and good teacher.

5. Clean and sandy beach.

6. The period after Maths.

A. Replace the words in colour in these sentences with the words from the box.(page no-51)

1. The ditch was very wide with pointed and steep sides.

Ans. Sharp

2. They were all very pleased to see how easily he did it.

Ans. Delighted

3. Soon, they heard strange noises from deep inside the forest.

Ans. Funny and unusual.

4. "That is a great idea." said the Lion.

Ans. Wonderful

5. Dorothy screamed and the scarecrow fell over backward.

Ans. Shouted.

6. The Tin Woodman chopped away the end of the tree that was on their side of the ditch.

Ans. Cut down

B. Complete these sentences with the correct phrases from the box. (Page no-52)

1. The kangaroo jumped over the fence and went to the other side.

2. Karan shot the ball through the air and scored a goal.

3. We did not know the way to the playground, so we decided to walk along the road.

4. The lamp post fell on the road with a crash because of the strong wind.

5. Do not shout or the rabbits will run away out of fright.

EMMANUEL MISSION SR SEC SCHOOL, BEAWAR
MATHEMATICS
CLASS : III
Unit - 6 : Division

Ex - 6.4

Q1.

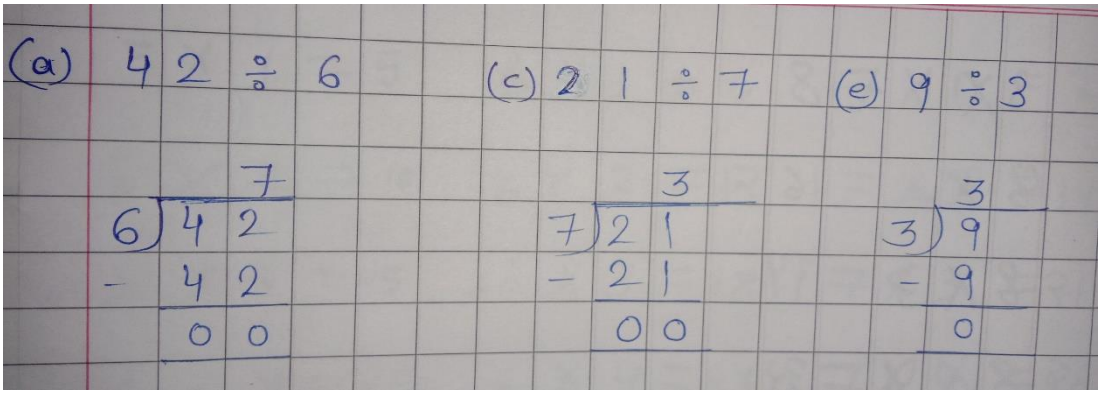

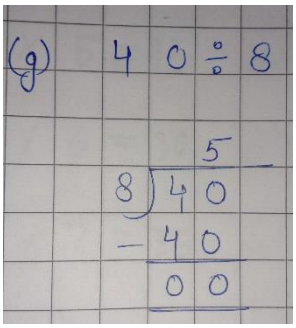

Complete the following question using the long division method :

Note - Do Q 1- b, d, f and h in your HW notebook.

Q2.

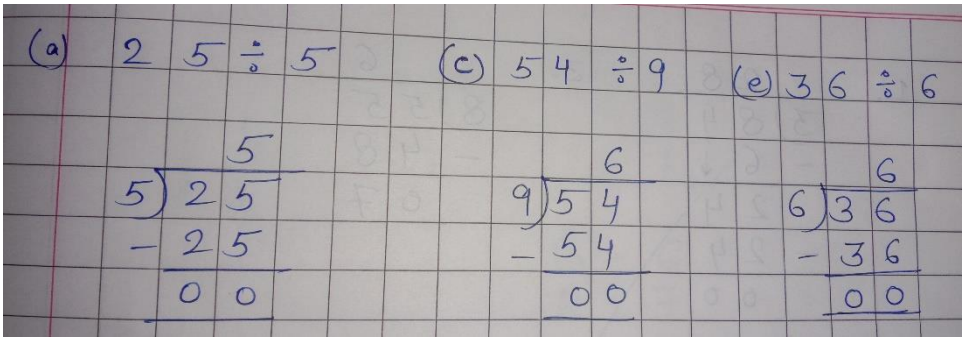

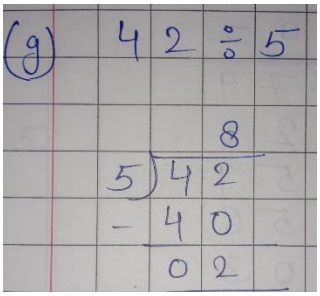

Divide by long division method :

Note - Do Q2. - b, d, f and h in your HW notebook.

Ex - 6.5

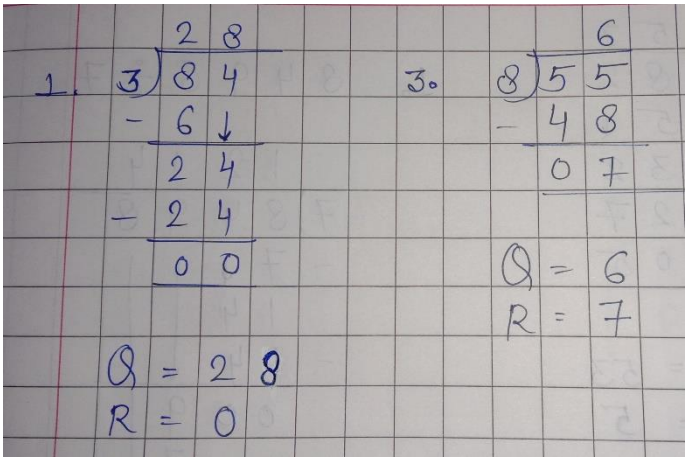

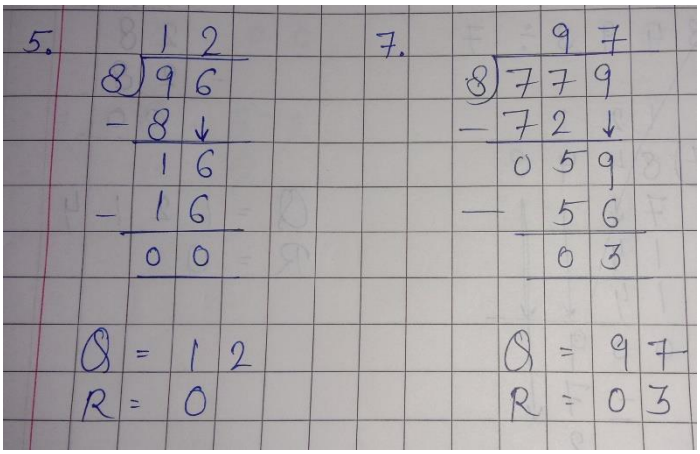

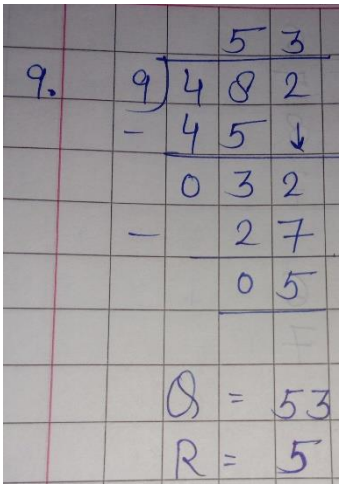

Q. Solve the following and find quotient and remainder :

Note - Do Q. 2, 4 , 6 , 8 and 10 in your HW notebook.

<u>Ex 6.6</u>

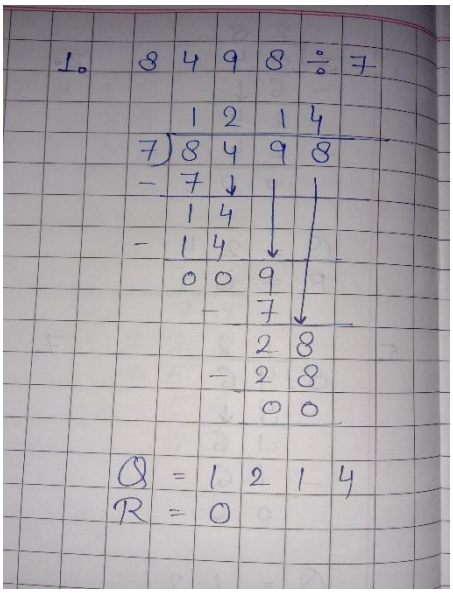

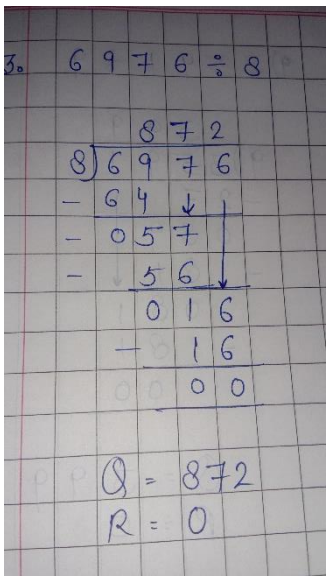

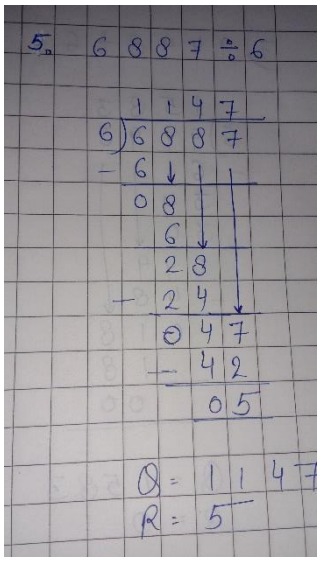

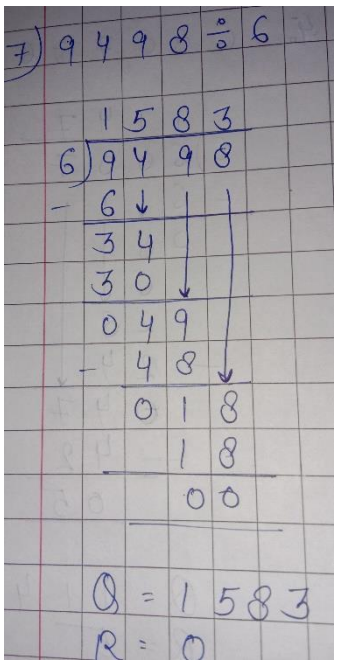

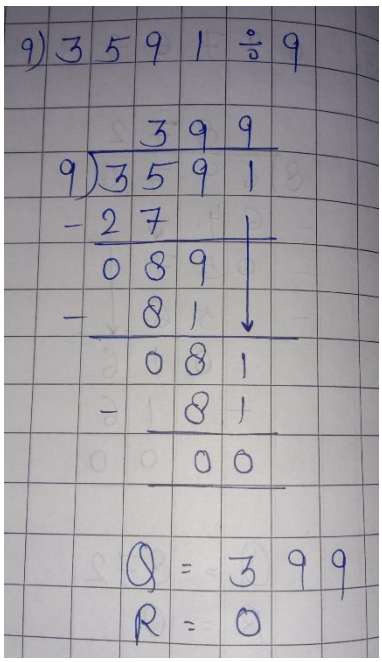

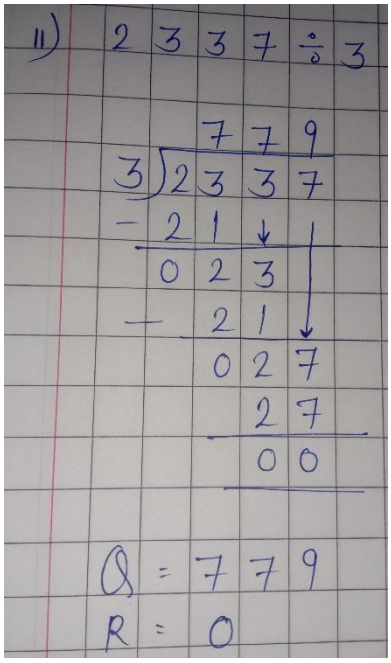

Q. Divide and find quotient and remainder :

Note - Do Q 2 , 4 , 6 , 8 , 10 and 12 in your HW notebook.

EMMANUEL MISSION SR SEC SCHOOL, BEAWAR

SCIENCE

CLASS : III

Self Assessment – Chapter 7 & 8

A. Tick (✓) the correct answer:-

1. Which of these is a perching bird?

(a) woodpecker (b) pigeon (c) hen

2. Blood goes to different part of the body through

(a) blood vessels (b) spinal cord (c) nerves

B. Fill in the blanks

1. Most birds have _____ toes.
2. _____ feathers keep the bird's body warm.
3. Parakeets have strong _____ beaks.

C. Write T for true and f for false

1. Birds do not have teeth. [ ]
2. An eagle does not make a nest. [ ]

D. Answer These Questions

Q.1 What special features help a bird to fly?

Q.2 What is the role of nerves system?

Q.3 What is the role of skeletal system?

EMMANUEL MISSION SR SEC SCHOOL, BEAWAR

SOCIAL STUDIES

CLASS : III

Assignment – X

(Based on chapter 7)

Marks – 10 MM

A. Tick the correct answer:-

1. Which of these is the harvest festival of Tamil Nadu?
(a) Pongal (b) Onam (c) Bihu

2. Which of these is a religious festival?
(a) Eid (b) Pongal (c) Republic Day

3. Which of these is a spring festival of Mizoram?
(a) Wangala (b) Hornbill (c) Chapchar kut

B. Fill in the blanks:-

1. Dussehra of _____ and _____is famous all over the country.
2. Independence Day is celebrated at _____ in Delhi.
3. _____is the festival of lights.
4. A_____ Festival is a festival celebrated by the whole country.

C. Write the dates on which these festivals are celebrated.

1. **Independence Day:- _____**
2. **Gandhi Jayanti:- _____**

D. Answer these questions:-

1. How do we celebrate Christmas?
2. Why do we celebrate festivals?
3. When did India become a Republic?
4. Raman's birthday falls on the day of a national festival in August. Name it.

EMMANUEL MISSION SR SEC SCHOOL, BEAWAR

COMPUTER

CLASS : III

Self Assessment : Evaluation Sheet – 1

- **Answer the following questions: (marks – 5)**

  a. What is IPO cycle?

  b. What is the purpose of an Input device?

EMMANUEL MISSION SR SEC SCHOOL, BEAWAR

MORAL SCIENCE

CLASS : III

Assignment – X

(Based on Chapter 6)

Marks – 10 MM

A. Complete the sentence.

1. When the teacher is teaching in class, I will _____.
2. I will always pay attention _____.
3. When my parents tell me anything, I will _____.

B. Write True or false.

1. Dedication towards work is very important to succeed.
2. The doctors said that Nalini had cancer.
3. We ask God to remove all the problems from our life.
4. Nalini scored very good marks in her final examination.

C. Answer in one or two words:

1. Why were the teachers and principal impressed with Nalini?
2. Why do we pray to God?
3. Why was Nalini angry with God?